Memory

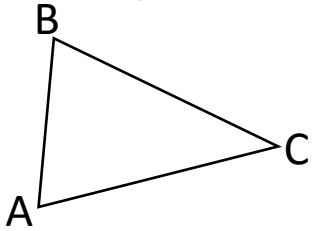

$ABC = 180^o$

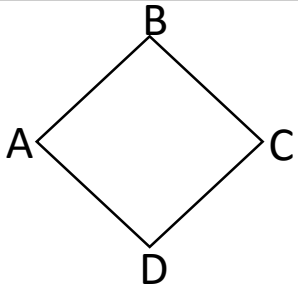

$ABCD = 360^o$

RoK

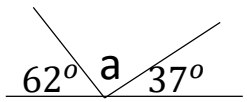

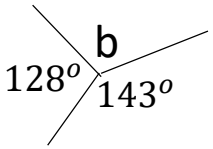

Calculate the size of the missing angles

Literacy

Describe similarities and differences of properties between isosceles, right-angled, scalene and equilateral triangles.

Skill 1

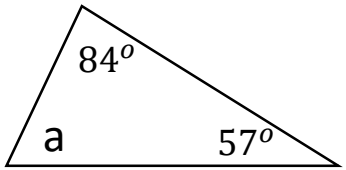

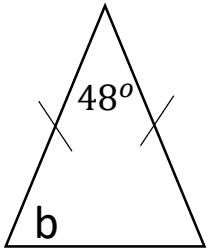

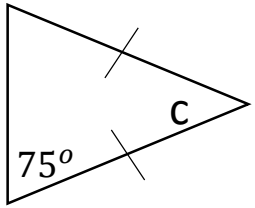

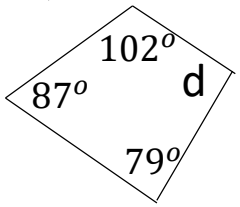

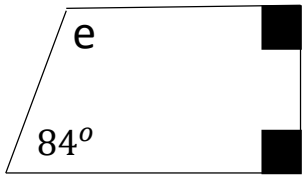

Calculate the size of the missing angles

Skill 2

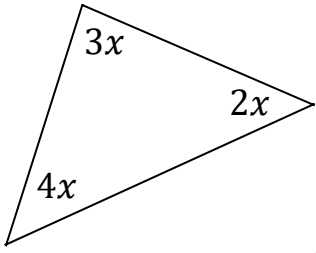

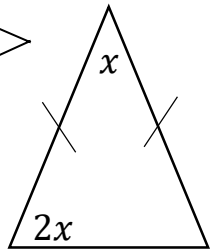

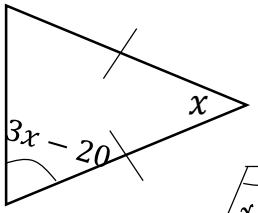

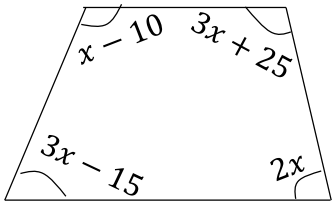

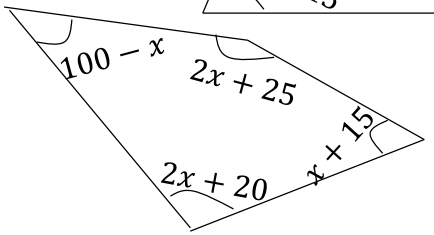

Calculate the value of x.

Stretch

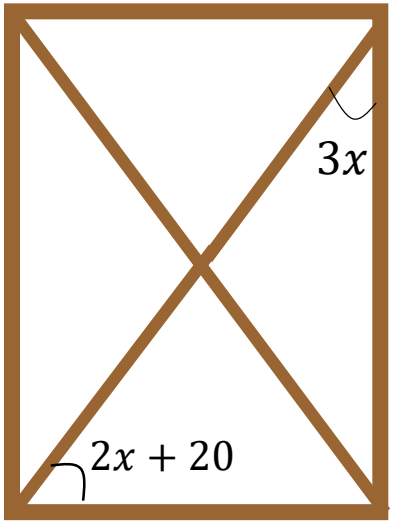

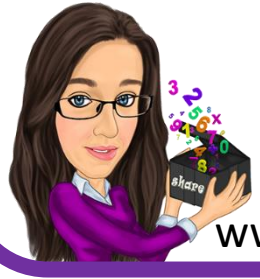

A builder is building an x frame for a stud wall. The angles need to be accurate, for the stud wall to be safe. Can you help him accurately calculate the angles?

Angle Skills
Forming and
Solving Equations

www.missbsresources.com